Identifying Sides

1 Complete the table.

	shape	name of shape	number of sides
(a)	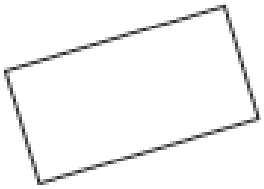		
(b)	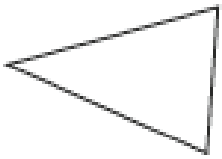		
(c)	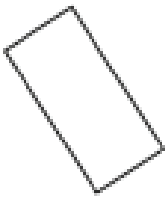		
(d)	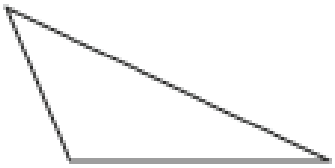		
(e)	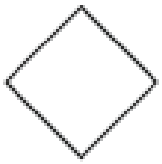		

2 How many sides does each shape have?

(a)

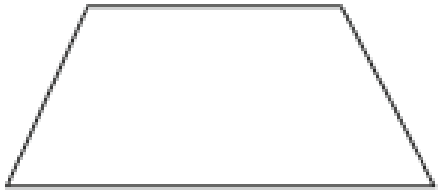

sides

(b)

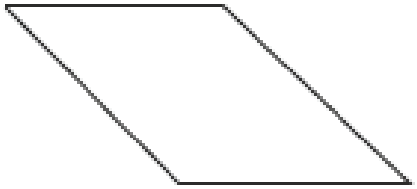

sides

(c)

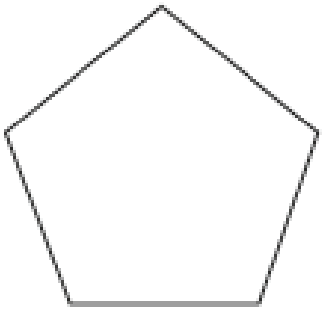

sides

(d)

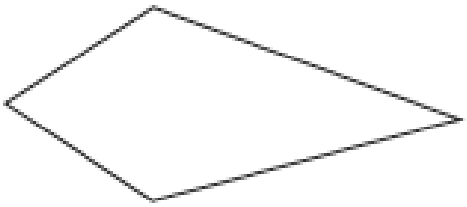

sides

(e)

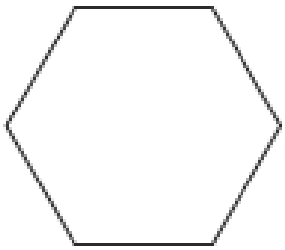

sides