Describing Three-Dimensional Shapes

1 Name the solid that is formed by folding the flat shapes below.

(a)

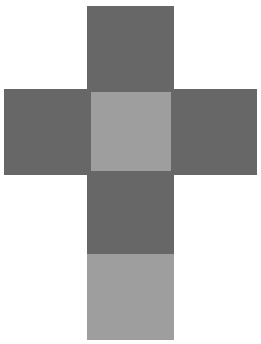

(b)

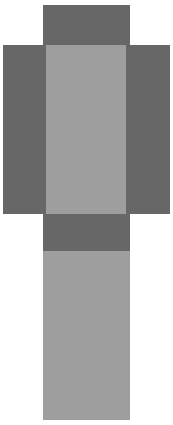

(c)

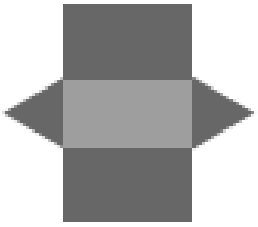

(d)

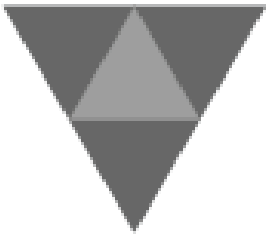

2 Describe the following solids by completing the table.

	name	number of faces	shapes of faces	example
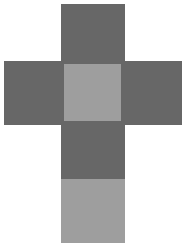				
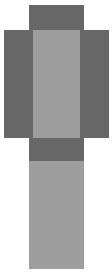				
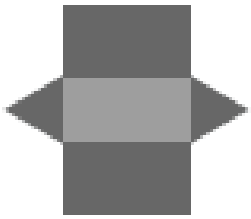				
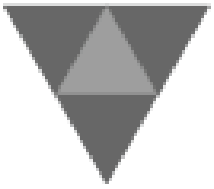				

3 Name the shape of the shaded flat face on each of the objects below.

object	shape of shaded face
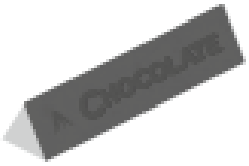	
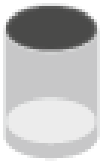	
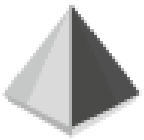	
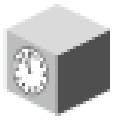	
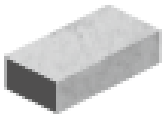	